1-1 Functions - Example 1

1-1 Functions - Example 1

Example: Determine if the function:

$$f(x) = 2x + 3$$

is a 1-1 function.

1-1 Functions - Example 1

Example: Determine if the function:

$$f(x) = 2x + 3$$

is a 1-1 function.

Recall: A function is 1-1 if no two pairs have the same $y-$value.

1-1 Functions - Example 1

Example: Determine if the function:

$$f(x) = 2x + 3$$

is a 1-1 function.

Recall: A function is 1-1 if no two pairs have the same $y-$value.

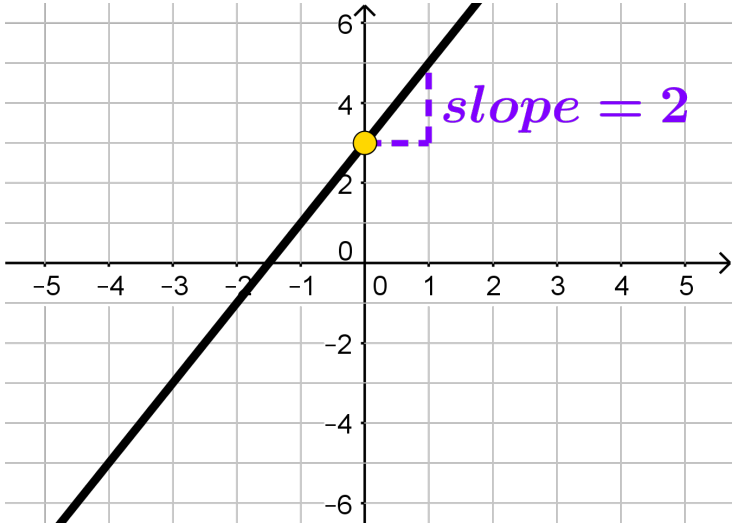

To see if f is 1-1, we can graph $f(x) = 2x + 3$ because it is line with: $y-$intercept at $(0, 3)$ and slope=2

1-1 Functions - Example 1

Example: Determine if the function:

$$f(x) = 2x + 3$$

is a 1-1 function.

Recall: A function is 1-1 if no two pairs have the same $y-$value.

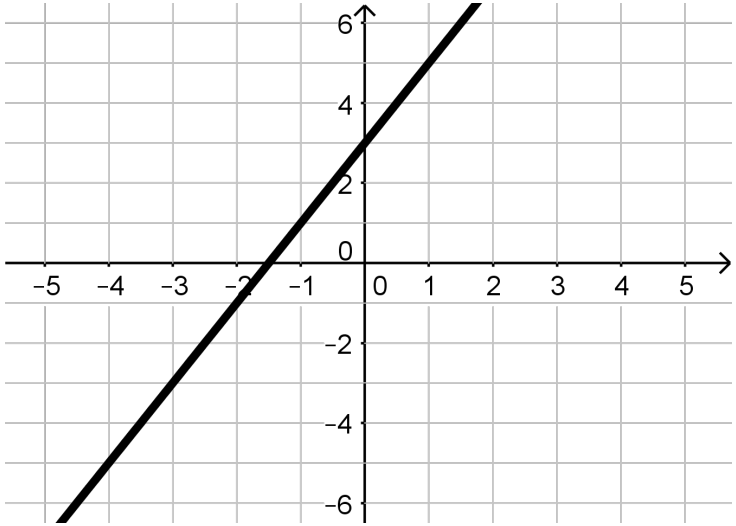

To see if f is 1-1, we can graph $f(x) = 2x + 3$ because it is line with: $y-$intercept at $(0, 3)$ and slope=2

We need to look at the $y-$values and see if any is shared by two points

1-1 Functions - Example 1

Example: Determine if the function:

$$f(x) = 2x + 3$$

is a 1-1 function.

Recall: A function is 1-1 if no two pairs have the same $y-$value.

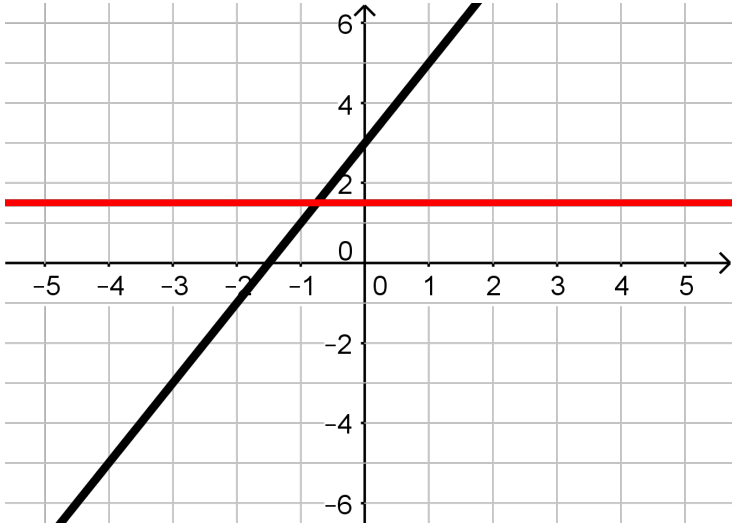

To see if f is 1-1, we can graph $f(x) = 2x + 3$ because it is line with:

$y-$intercept at $(0, 3)$ and slope=2

We need to look at the $y-$values and see if any is shared by two points

To do visualize this, we can draw a horizontal line at each $y-$value

1-1 Functions - Example 1

Example: Determine if the function:

$$f(x) = 2x + 3$$

is a 1-1 function.

Recall: A function is 1-1 if no two pairs have the same $y-$value.

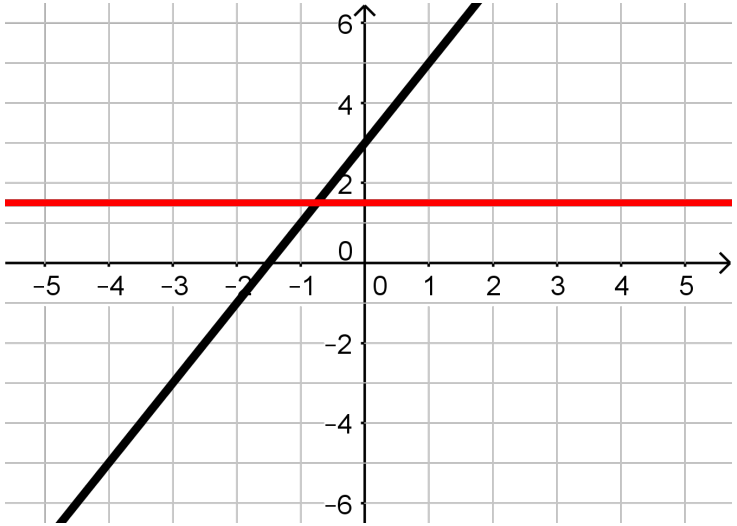

To see if f is 1-1, we can graph $f(x) = 2x + 3$ because it is line with:

$y-$intercept at $(0, 3)$ and slope=2

We need to look at the $y-$values and see if any is shared by two points

To do visualize this, we can draw a horizontal line at each $y-$value

Is our $y-$value shared by 2 or more points?

1-1 Functions - Example 1

Example: Determine if the function:

$$f(x) = 2x + 3$$

is a 1-1 function.

Recall: A function is 1-1 if no two pairs have the same $y-$value.

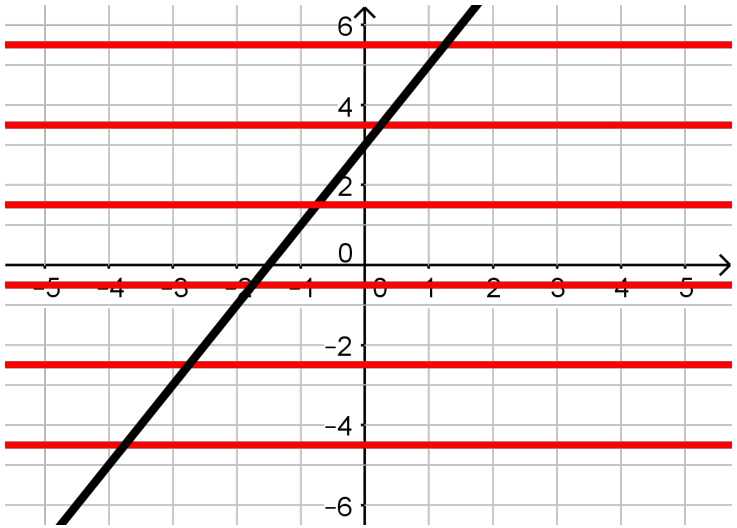

To see if f is 1-1, we can graph $f(x) = 2x + 3$ because it is line with:

$y-$intercept at $(0, 3)$ and slope=2

We need to look at the $y-$values and see if any is shared by two points

To do visualize this, we can draw a horizontal line at each $y-$value

Is our $y-$value shared by 2 or more points?

We should check this at *every* $y-$value

1-1 Functions - Example 1

Example: Determine if the function:

$$f(x) = 2x + 3$$

is a 1-1 function.

Recall: A function is 1-1 if no two pairs have the same $y-$value.

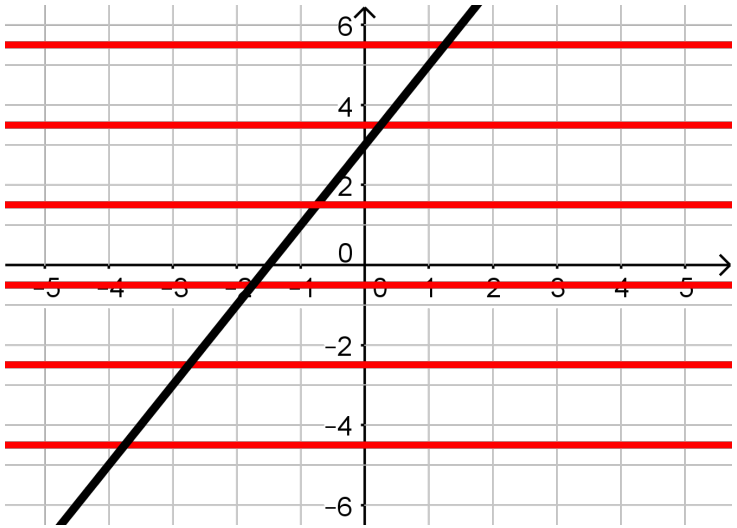

To see if f is 1-1, we can graph $f(x) = 2x + 3$ because it is line with:

$y-$intercept at $(0, 3)$ and slope=2

We need to look at the $y-$values and see if any is shared by two points

To do visualize this, we can draw a horizontal line at each $y-$value

Is our $y-$value shared by 2 or more points?

We should check this at *every* $y-$value

There are infinitely many $y-$values, so we can't draw a line at each one!

1-1 Functions - Example 1

Example: Determine if the function:

$$f(x) = 2x + 3$$

is a 1-1 function.

Recall: A function is 1-1 if no two pairs have the same $y-$value.

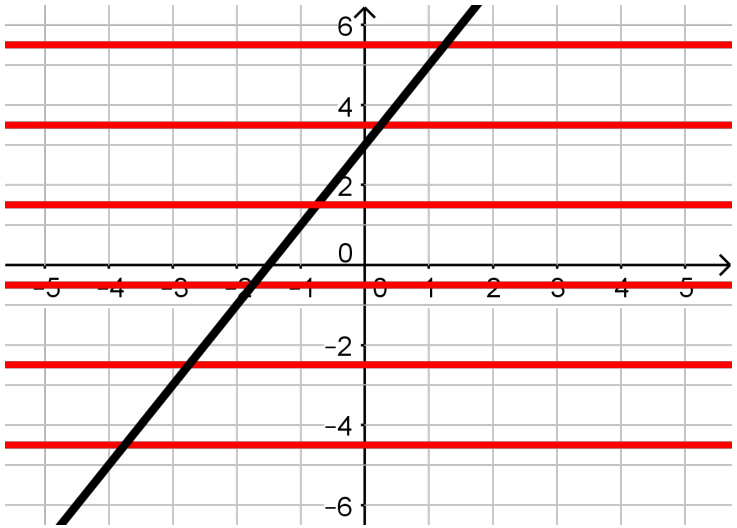

To see if f is 1-1, we can graph $f(x) = 2x + 3$ because it is line with:

$y-$intercept at $(0, 3)$ and slope=2

We need to look at the $y-$values and see if any is shared by two points

To do visualize this, we can draw a horizontal line at each $y-$value

Is our $y-$value shared by 2 or more points?

We should check this at *every* $y-$value

There are infinitely many $y-$values, so we can't draw a line at each one!

Looking at the graph, we see that no $y-$value is shared by two points.

1-1 Functions - Example 1

Example: Determine if the function:

$$f(x) = 2x + 3$$

is a 1-1 function.

Recall: A function is 1-1 if no two pairs have the same $y-$value.

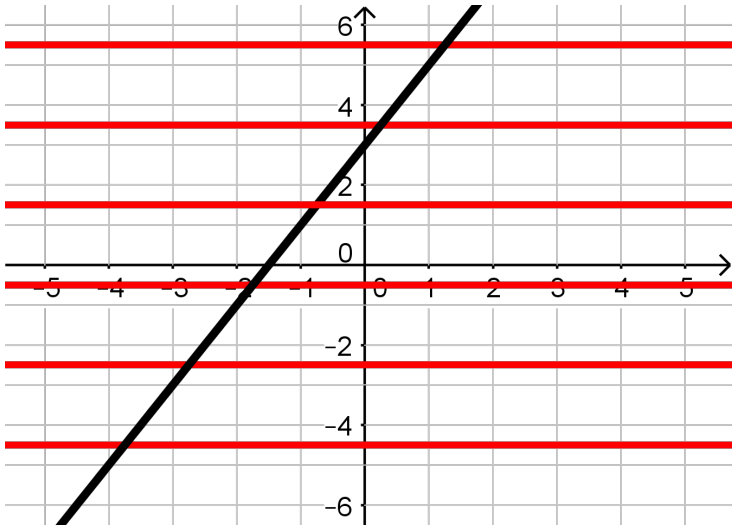

To see if f is 1-1, we can graph $f(x) = 2x + 3$ because it is line with:

$y-$intercept at $(0, 3)$ and slope=2

We need to look at the $y-$values and see if any is shared by two points

To do visualize this, we can draw a horizontal line at each $y-$value

Is our $y-$value shared by 2 or more points?

We should check this at *every* $y-$value

There are infinitely many $y-$values, so we can't draw a line at each one!

Looking at the graph, we see that no $y-$value is shared by two points.

Conclusion: The function $f(x) = 2x + 3$ is a 1-1 function.