Dilations, Reflections, Translations, oh my! (Example 2)

Dilations, Reflections, Translations, oh my! (Example 2)

Example: Sketch the graph of

$$y = 2\sqrt[3]{x-1} + 3$$

Dilations, Reflections, Translations, oh my! (Example 2)

Example: Sketch the graph of

$$y = 2\sqrt[3]{x-1} + 3$$

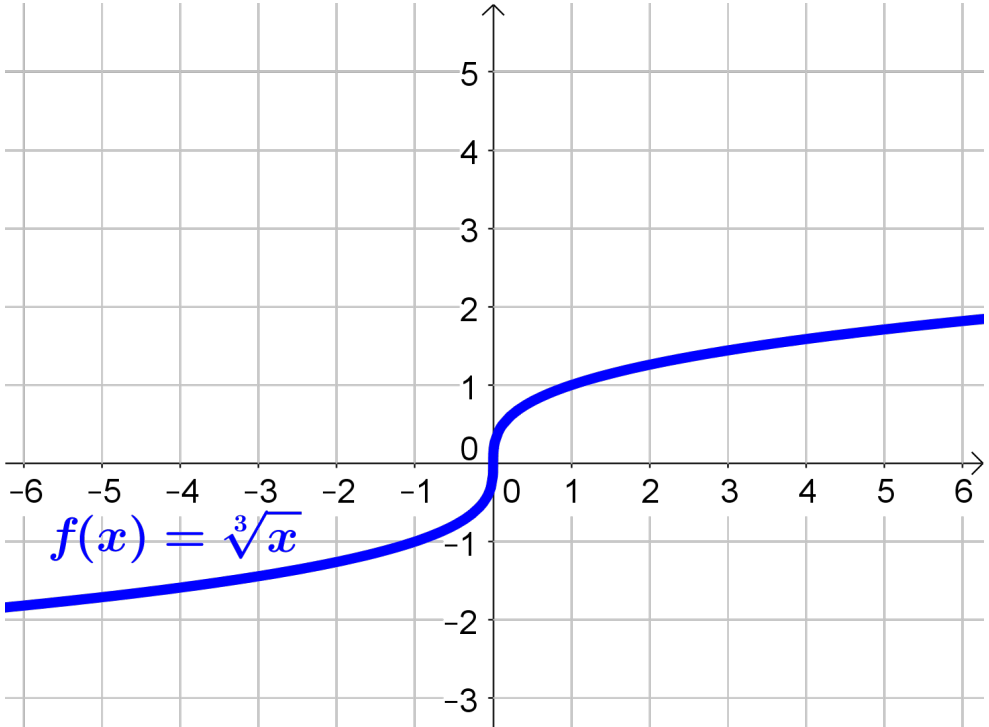

Here, we want to start with the basic graph: $f(x) = \sqrt[3]{x}$

Dilations, Reflections, Translations, oh my! (Example 2)

Example: Sketch the graph of

$$y = 2\sqrt[3]{x-1}+3$$

Here, we want to start with the basic graph: $f(x) = \sqrt[3]{x}$

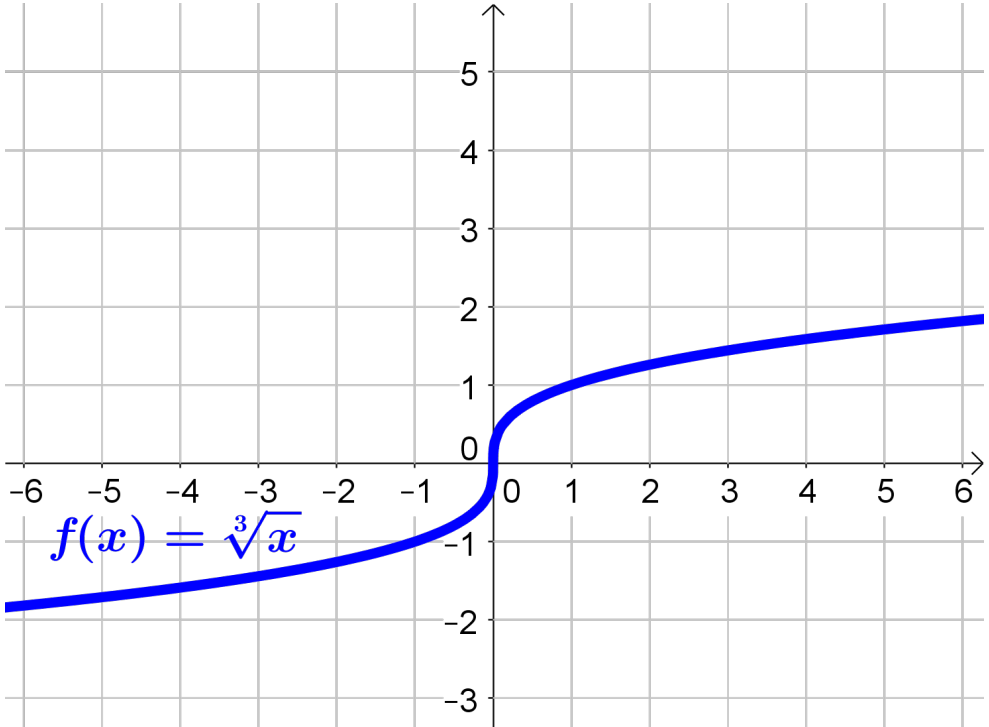

We have three changes to make

Dilations, Reflections, Translations, oh my! (Example 2)

Example: Sketch the graph of

$$y = 2\sqrt[3]{x-1}+3$$

Here, we want to start with the basic graph: $f(x) = \sqrt[3]{x}$

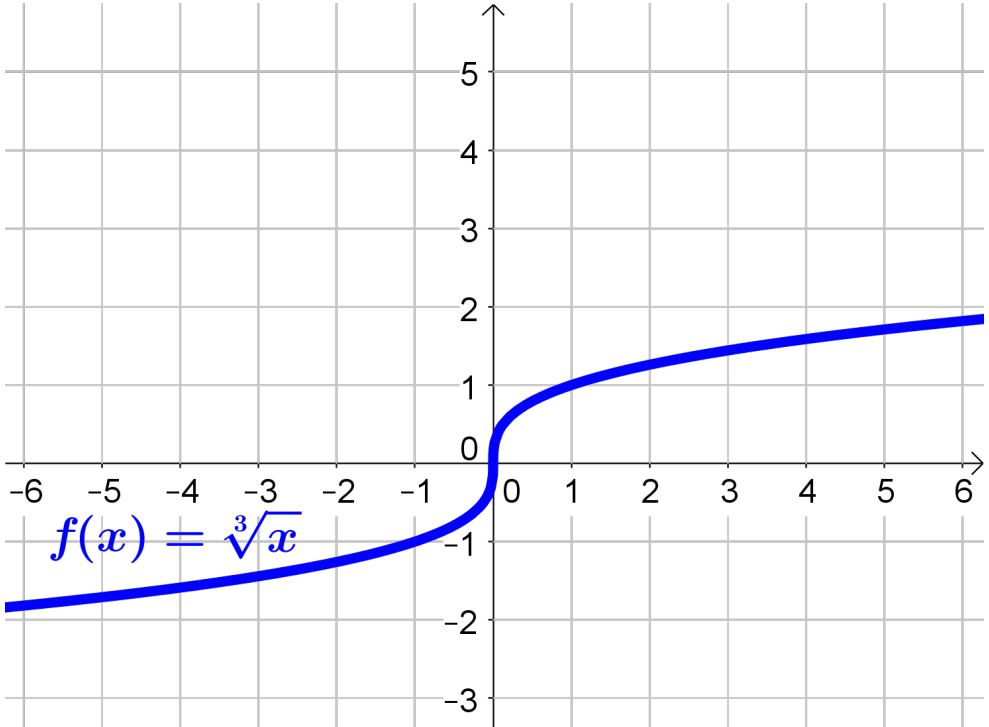

We have three changes to make; what order to do them in?

Dilations, Reflections, Translations, oh my! (Example 2)

Example: Sketch the graph of

$$y = 2\sqrt[3]{x-1}+3$$

Here, we want to start with the basic graph: $f(x) = \sqrt[3]{x}$
We have three changes to make; what order to do them in?

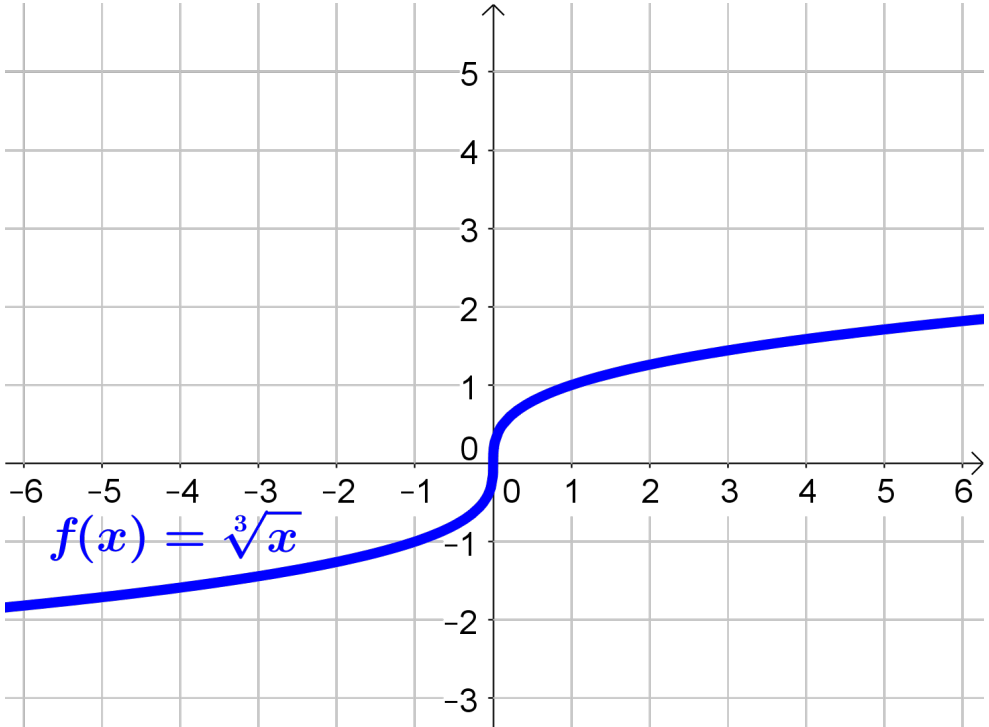

It is a good rule of thumb to follow order of operations.

Dilations, Reflections, Translations, oh my! (Example 2)

Example: Sketch the graph of

$$y = 2\sqrt[3]{x-1}+3$$

Here, we want to start with the basic graph: $f(x) = \sqrt[3]{x}$
We have three changes to make; what order to do them in?
It is a good rule of thumb to follow order of operations.

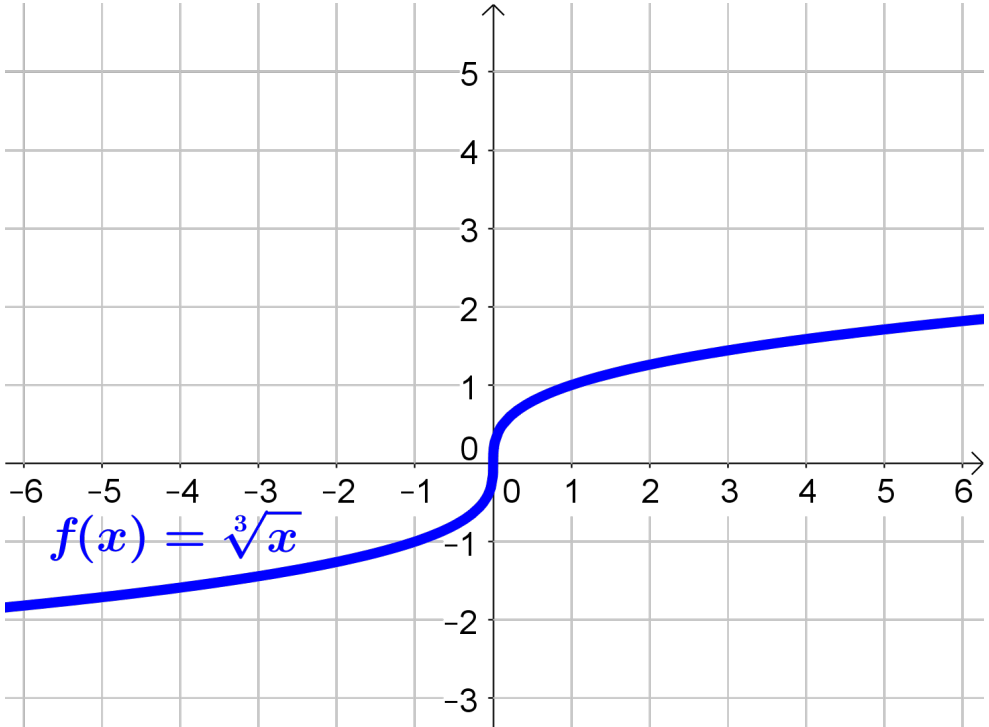

The first change to happen to x in $\sqrt[3]{x}$ is subtracting 1 from x

Dilations, Reflections, Translations, oh my! (Example 2)

Example: Sketch the graph of

$$y = 2\sqrt[3]{x-1}+3$$

Here, we want to start with the basic graph: $f(x) = \sqrt[3]{x}$
We have three changes to make; what order to do them in?
It is a good rule of thumb to follow order of operations.
The first change to happen to x in $\sqrt[3]{x}$ is subtracting 1 from x

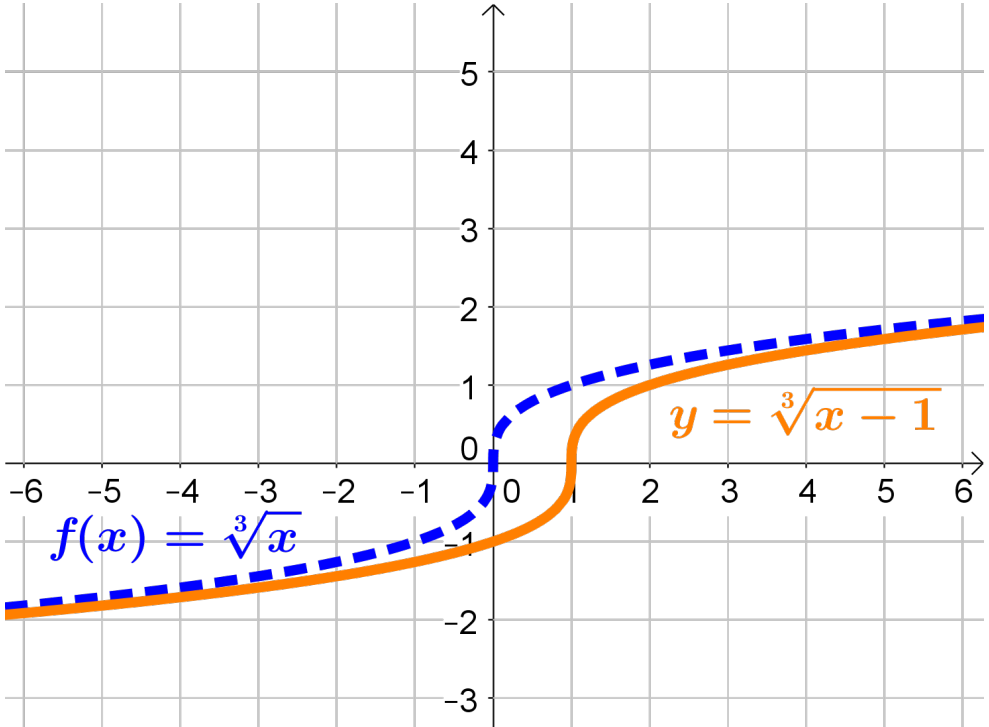

Subtracting 1 from x causes a Horizontal Shift to the right by 1

Dilations, Reflections, Translations, oh my! (Example 2)

Example: Sketch the graph of

$$y = 2\sqrt[3]{x-1}+3$$

Here, we want to start with the basic graph: $f(x) = \sqrt[3]{x}$
We have three changes to make; what order to do them in?
It is a good rule of thumb to follow order of operations.
The first change to happen to x in $\sqrt[3]{x}$ is subtracting 1 from x
Subtracting 1 from x causes a ▸ Horizontal Shift to the right by 1

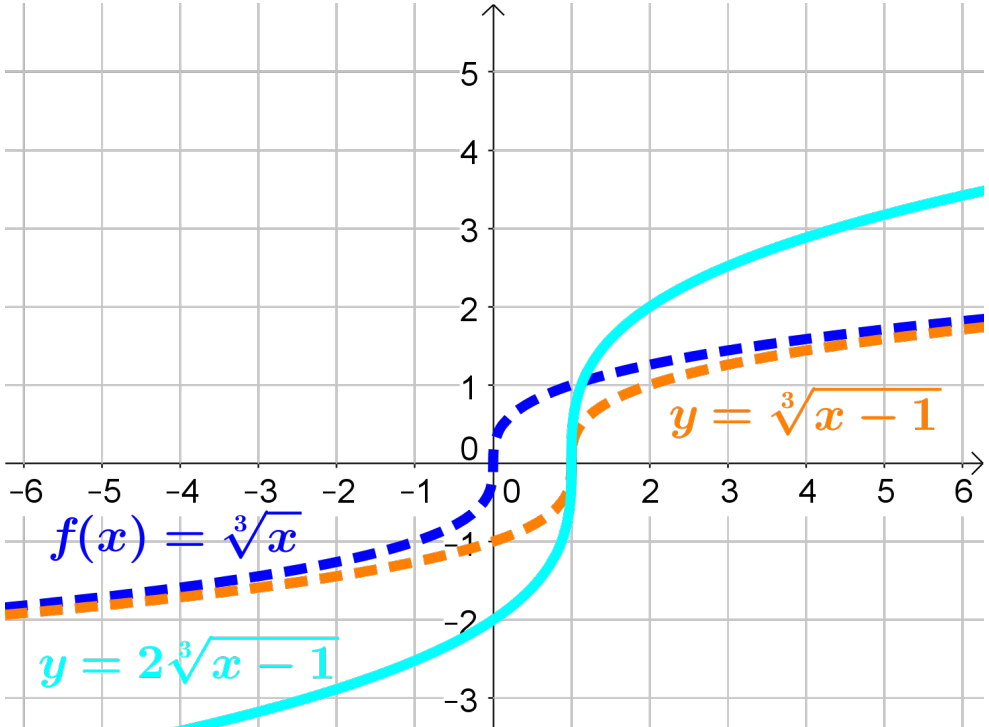

▸ Multiplying $\sqrt[3]{x-1}$ by 2 stretches the graph vertically by 2

Dilations, Reflections, Translations, oh my! (Example 2)

Example: Sketch the graph of

$$y = 2\sqrt[3]{x-1}+3$$

Here, we want to start with the basic graph: $f(x) = \sqrt[3]{x}$

We have three changes to make; what order to do them in?

It is a good rule of thumb to follow order of operations.

The first change to happen to x in $\sqrt[3]{x}$ is subtracting 1 from x

Subtracting 1 from x causes a Horizontal Shift to the right by 1

Multiplying $\sqrt[3]{x-1}$ by 2 stretches the graph vertically by 2

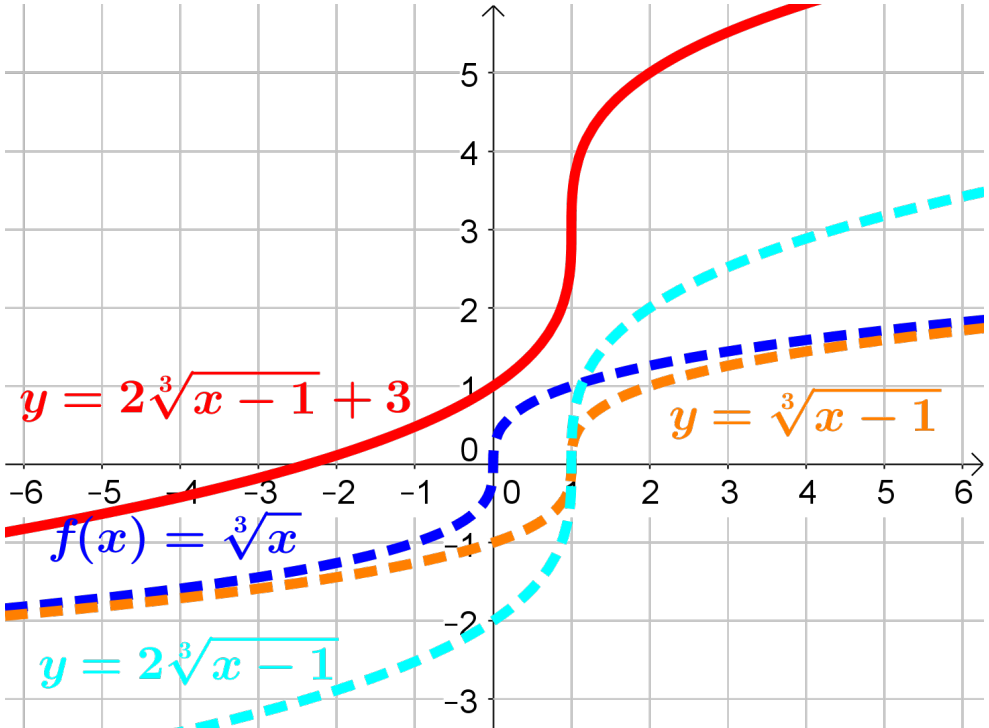

Adding 3 to $2\sqrt[3]{x-1}$ will Vertically Shift the graph up by 3

Dilations, Reflections, Translations, oh my! (Example 2)

Example: Sketch the graph of

$$y = 2\sqrt[3]{x-1}+3$$

Here, we want to start with the basic graph: $f(x) = \sqrt[3]{x}$
We have three changes to make; what order to do them in?
It is a good rule of thumb to follow order of operations.
The first change to happen to x in $\sqrt[3]{x}$ is subtracting 1 from x
Subtracting 1 from x causes a Horizontal Shift to the right by 1
Multiplying $\sqrt[3]{x-1}$ by 2 stretches the graph vertically by 2

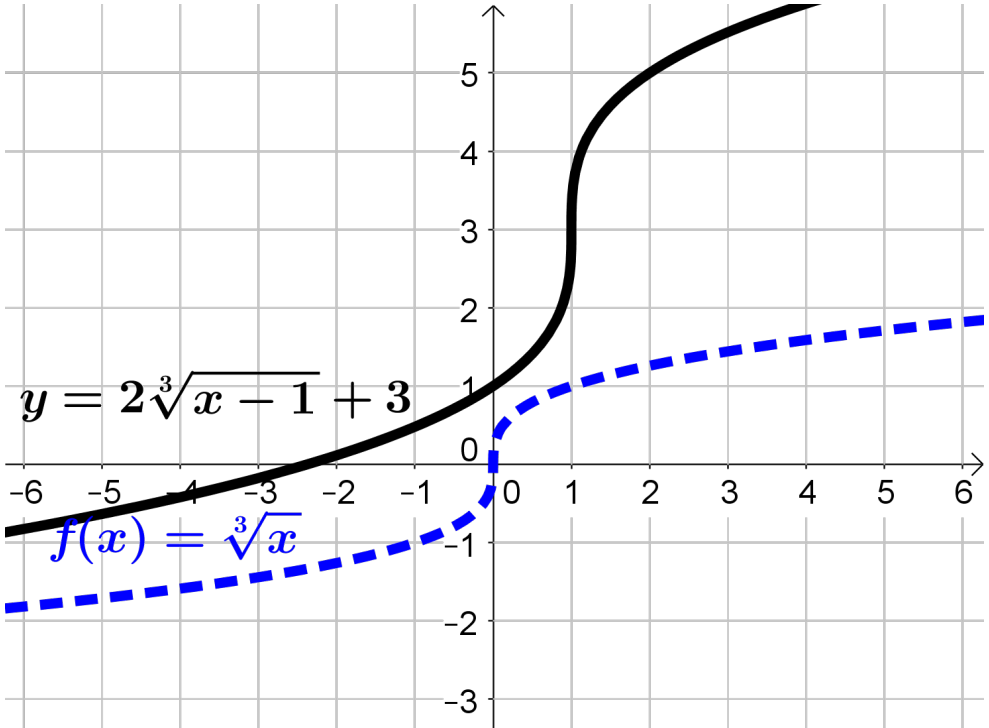

Adding 3 to $2\sqrt[3]{x-1}$ will Vertically Shift the graph up by 3